3

Circle the box that has 3 cones.

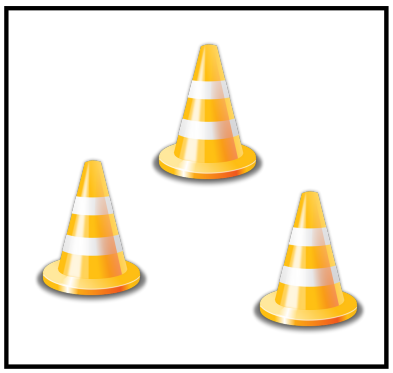

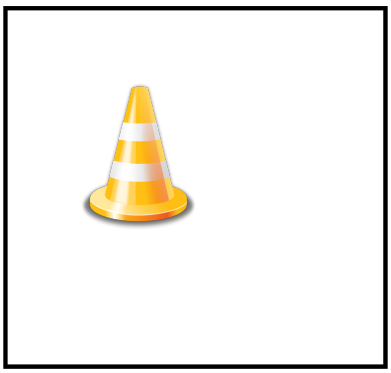

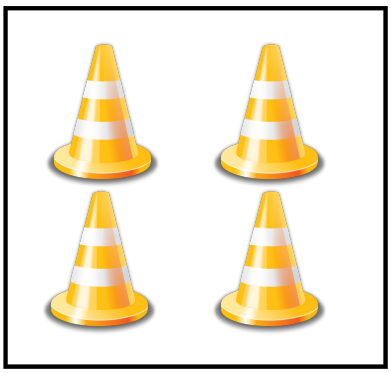

4

Circle the box that has 4 triangles.

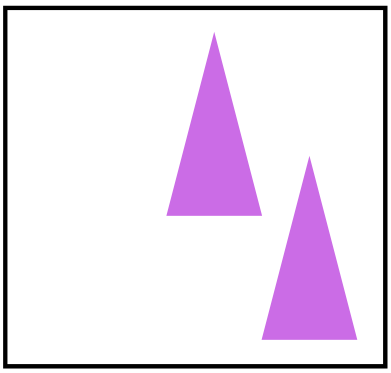

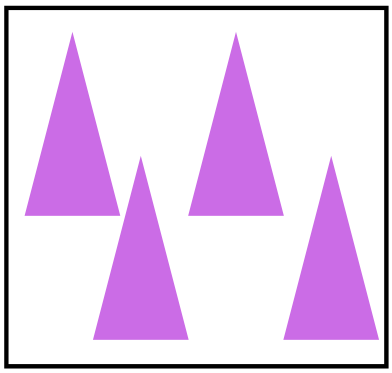

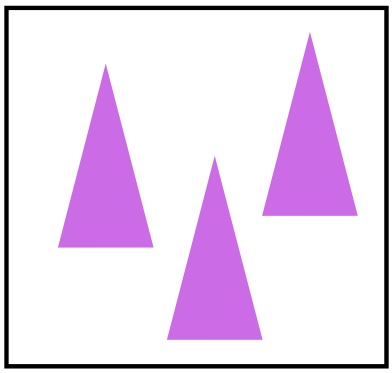